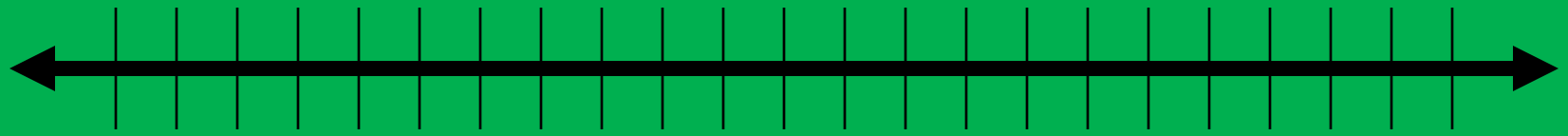

Real Numbers and the Number Line

© Bright in the Middle

Number Line

- Every single spot on the number line will **contain a REAL number**.
- These numbers can be rational or irrational!
- There are positive and negative numbers.

preview

© Bright in the Middle

Decimals

1) -1.5

2) 7.2

3) 6.374

4) 9.9

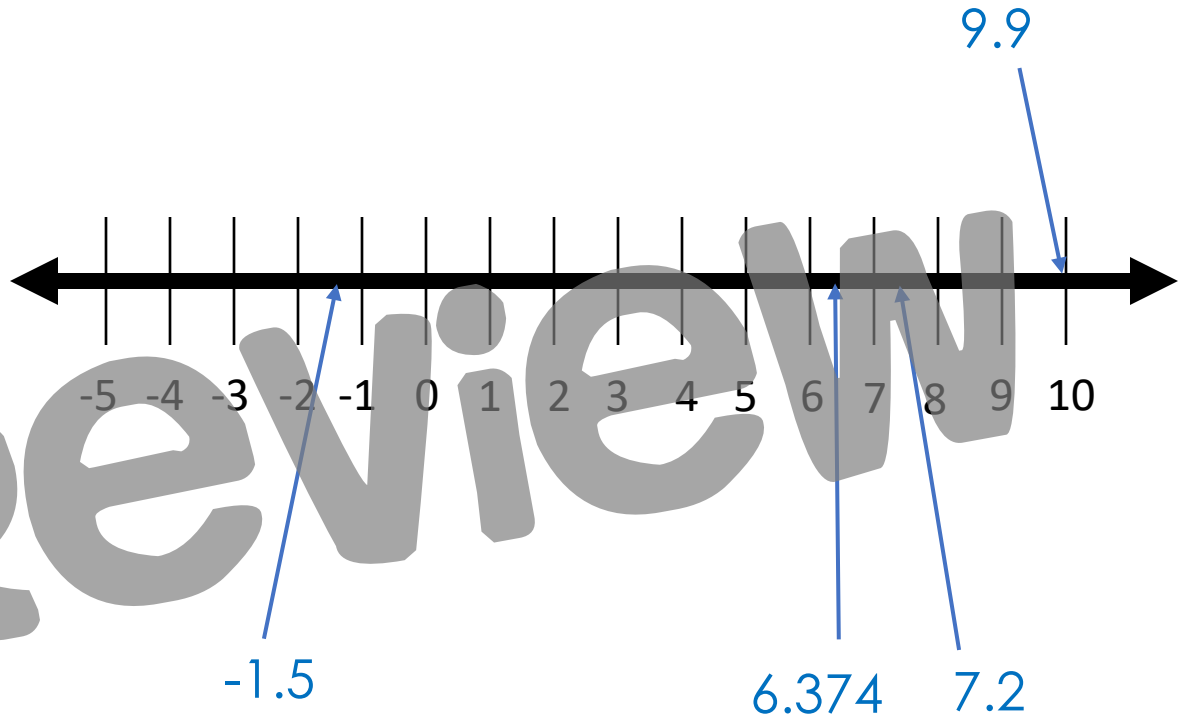

Least to greatest?

preview

© Bright in the Middle

Let's Practice!

1) -4

2) 1/5

3) 5.4

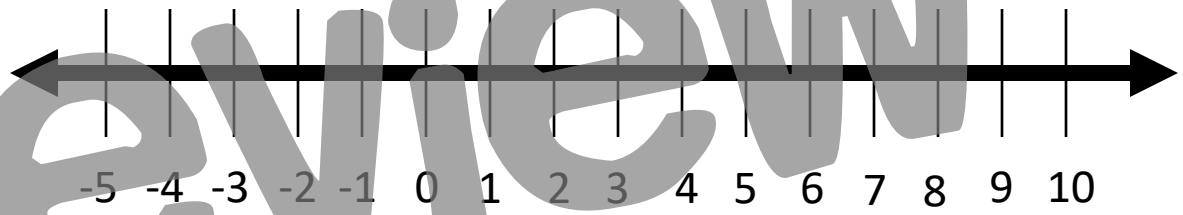

Least to greatest?

Preview

© Bright in the Middle

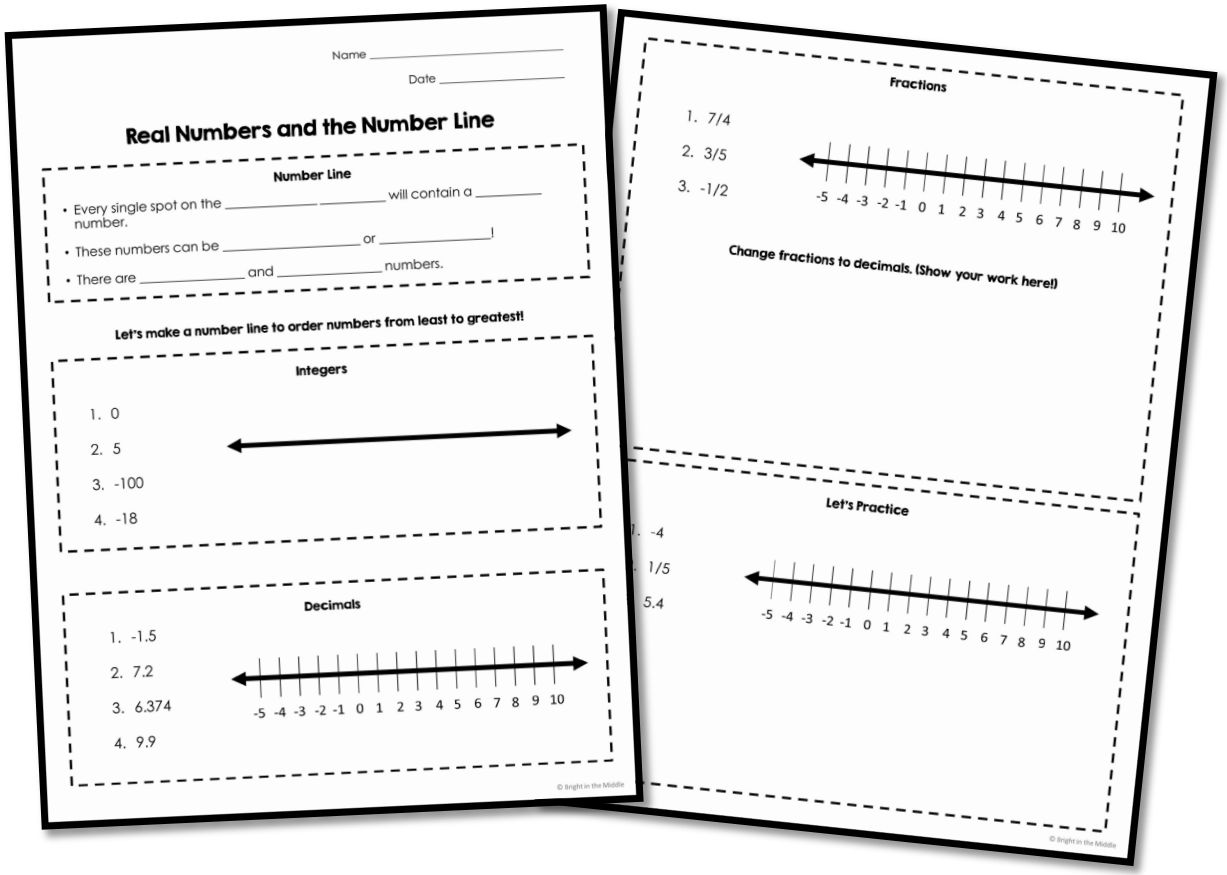

Name _____

Date _____

Real Numbers and the Number Line

Number Line

- Every single spot on the _____ _____ will contain a _____ number.
- These numbers can be _____ or _____!
- There are _____ and _____ numbers.

Let's make a number line to order numbers from least to greatest!

Integers

1. 0
2. 5
3. -100
4. -18

Decimals

1. -1.5
2. 7.2
3. 6.374
4. 9.9

-5 -4 -3 -2 -1 0 1 2 3 4 5 6 7 8 9 10

© Bright in the Middle

Fractions

1. 7/4
2. 3/5
3. -1/2

-5 -4 -3 -2 -1 0 1 2 3 4 5 6 7 8 9 10

Change fractions to decimals. (Show your work here!)

Let's Practice

1. -4
2. 1/5
3. 5.4

-5 -4 -3 -2 -1 0 1 2 3 4 5 6 7 8 9 10

© Bright in the Middle

With Guided Notes!

© Bright in the Middle